Unit 9 : Comparing Numbers

Friendly Notes

More or Less

We can compare numbers by counting, matching, or subtracting.

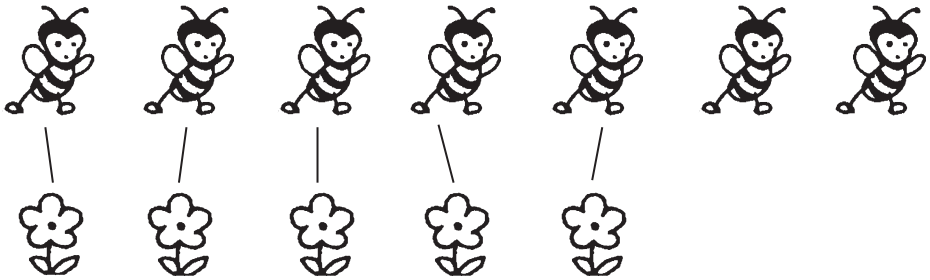

There are **more** bees than flowers.
There are **fewer** flowers than bees.

How many more bees than flowers are there?
Let us subtract to find the answer.

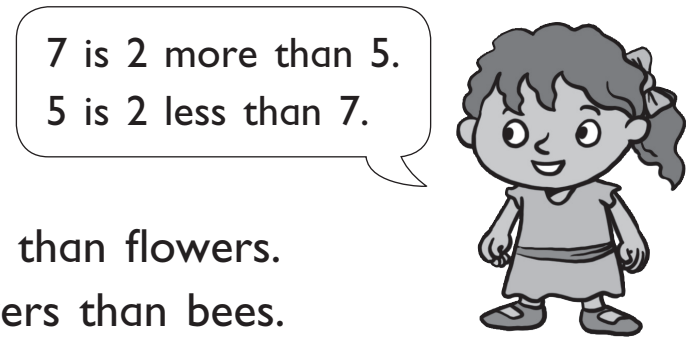

There are 7 bees.
There are 5 flowers.

$7 - 5 = 2$

There are **2 more** bees than flowers.
There are **2 fewer** flowers than bees.

© 2014 Marshall Cavendish Education Pte Ltd

MEP1 U9.indd 89 5/5/14 7:30 PM

We see that:

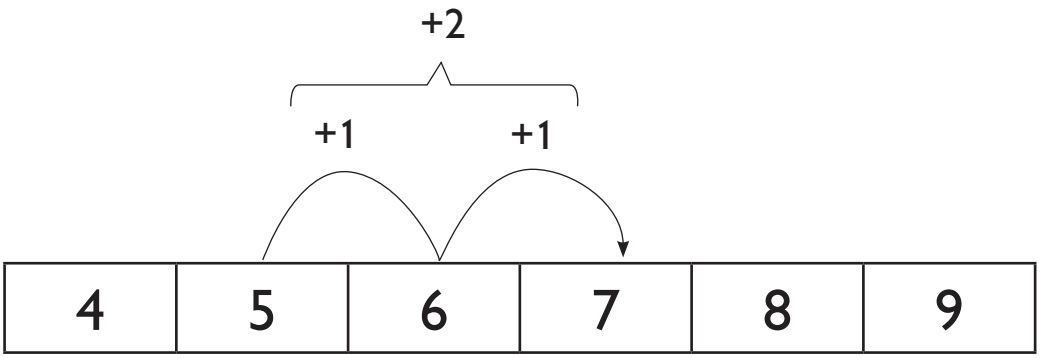

2 more than 5 is 7.

5 + 2 = 7

2 less than 7 is 5.

7 – 2 = 5

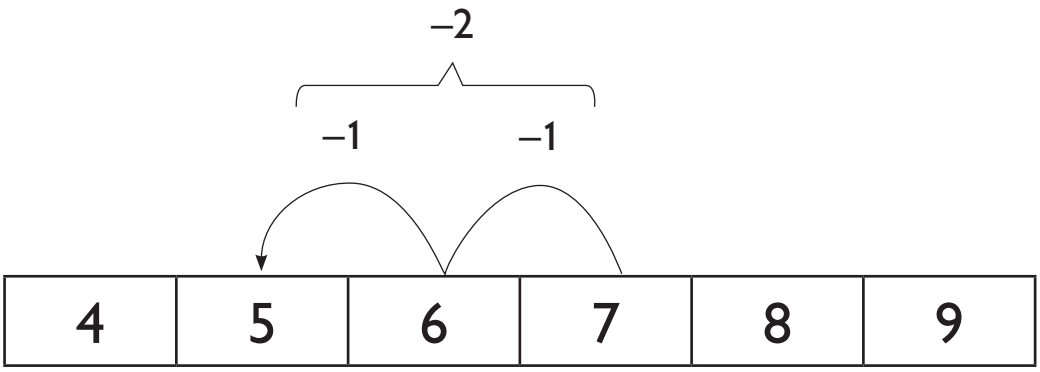

© 2014 Marshall Cavendish Education Pte Ltd

MEP1 U9.indd 90 5/5/14 7:30 PM