Unit 15 : Time

Friendly Notes

Telling and Estimating Time

We can tell the time by looking at the numbers on these clocks.

It is **3 o'clock**.
It is 3:00.

3:00

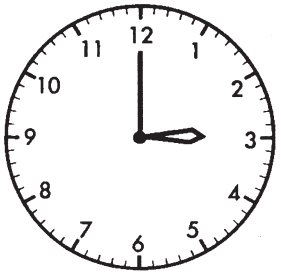

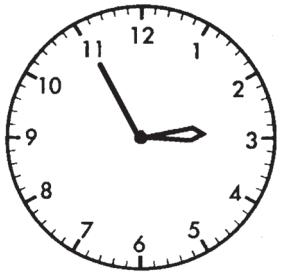

It is **not** 3 o'clock yet.
It is **almost** 3 o'clock.
It is **about** 3 o'clock.
It is **close** to 3 o'clock.
It is a **little before** 3 o'clock.

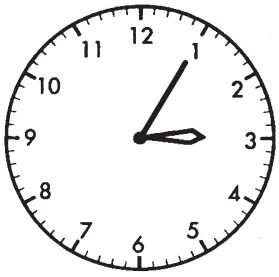

It is **after** 3 o'clock.
It is **a little after** 3 o'clock.

© 2014 Marshall Cavendish Education Pte Ltd

MEP1 U15.indd 151 5/5/14 8:36 PM

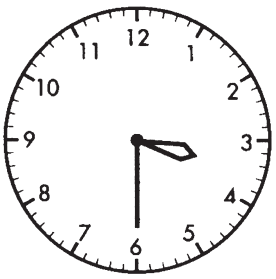

It is **half past 3**.
It is 3:30.

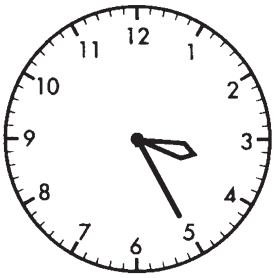

It is not half past 3 yet.
It is almost half past 3.
It is a little before half past 3.

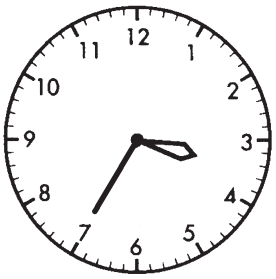

It is about half past 3.
It is a little after half past 3.

Study these clocks. What time is it?

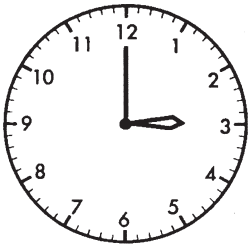

The time is 3:00.

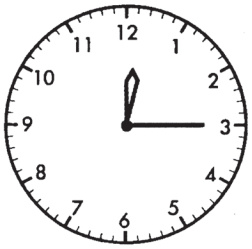

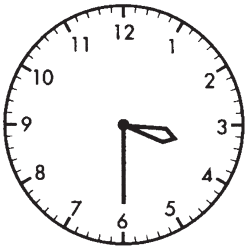

The time is not 3:00.
It is after 12:00.

3:30

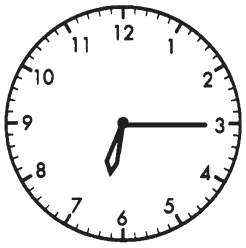

The time is 3:30.

The time is not 3:30.
It is after 6:00.

© 2014 Marshall Cavendish Education Pte Ltd
MEP1 U15.indd 152 5/5/14 8:36 PM